8 LOGICAL VENN DIAGRAMS

EXERCISE 8B

For SSC CHSL Exam

Direction: Select the Venn diagram that best illustrates the relationship between the following classes.

1. Lawyers, Architects, Human Beings **SSC CHSL 11/07/2019 (Shift-3)**

(a) 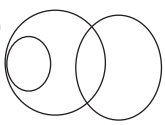
(b) 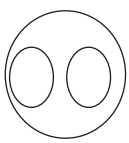
(c) 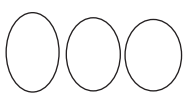
(d) 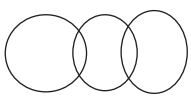

2. Ants, Butterflies, Insects **SSC CHSL 11/07/2019 (Shift-2)**

(a) 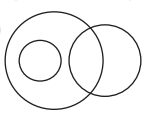
(b) 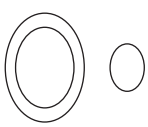
(c) 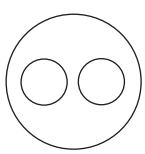
(d) 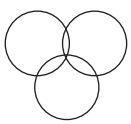

3. Wools, Wood, Leather **SSC CHSL 10/07/2019 (Shift-3)**

(a) 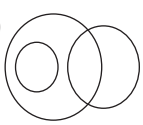
(b) 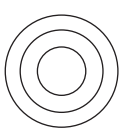
(c) 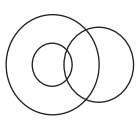
(d) 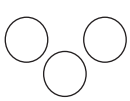

4. Flower, Roses, Yellow **SSC CHSL 10/07/2019 (Shift-2)**

(a) 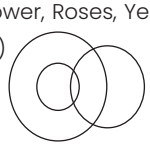
(b) 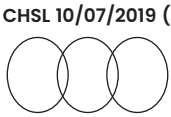
(c) 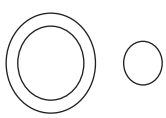
(d) 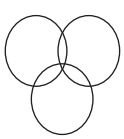

5. Pi, Theta, Symbols **SSC CHSL 10/07/2019 (Shift-1)**

(a) 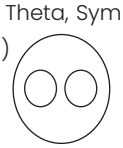
(b) 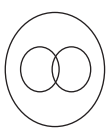
(c) 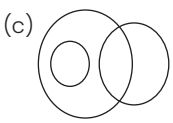
(d) 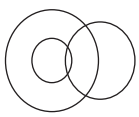

6. Heart, Body, House **SSC CHSL 09/07/2019 (Shift-2)**

(a) 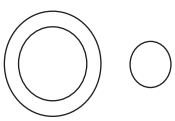
(b) 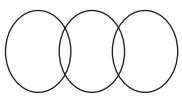
(c) 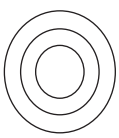
(d) 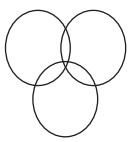

7. Engineers, Graduates, Males **SSC CHSL 09/07/2019 (Shift-1)**

(a) 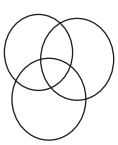
(b) 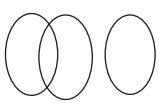
(c) 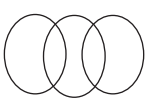
(d) 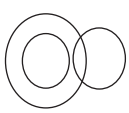

8. Food, Lentils, Pulses **SSC CHSL 08/07/2019 (Shift-3)**

(a) 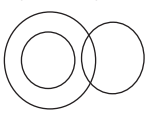
(b) 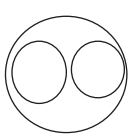
(c) 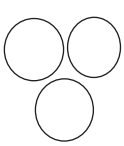
(d) 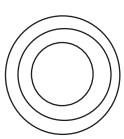

9. Mobile phones, Electronic devices, Laptops **SSC CHSL 08/07/2019 (Shift-1)**

(a) 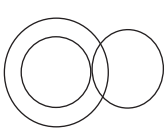
(b) 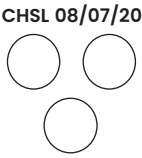
(c) 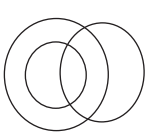
(d) 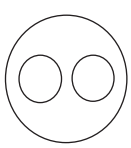

10. Metal, Iron, Mercury **SSC CHSL 05/07/2019 (Shift-3)**

(a) 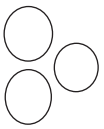
(b) 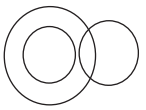
(c) 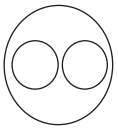
(d) 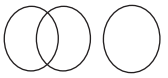

11. Mango, Eatables, Liquid **SSC CHSL 05/07/2019 (Shift-2)**

(a) 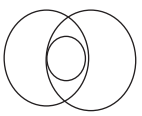
(b) 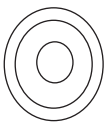
(c) 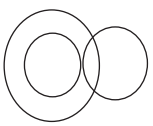
(d) 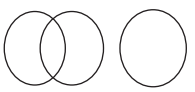

12. Fuel, Diesel, Liquid **SSC CHSL 05/07/2019 (Shift-1)**

(a) 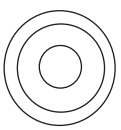
(b) 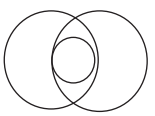
(c) 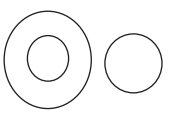
(d) 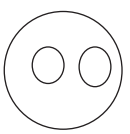

13. Moon, Venus, Universe **SSC CHSL 04/07/2019 (Shift-3)**

(a) 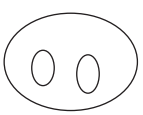
(b) 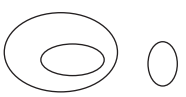
(c) 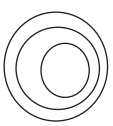
(d) 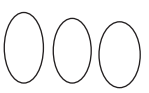

14. Sikkim, Manipal, Imphal **SSC CHSL 04/07/2019 (Shift-2)**

(a) 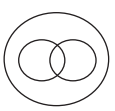
(b) 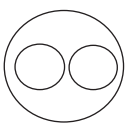
(c) 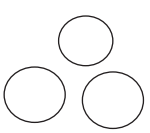
(d) 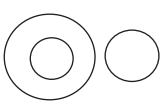

15. Cucumber, Spices, Food **SSC CHSL 04/07/2019 (Shift-1)**

(a) 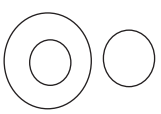
(b) 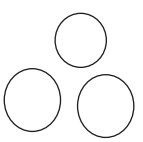
(c) 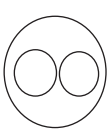
(d) 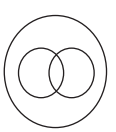

16. Women, Sisters, mothers **SSC CHSL 03/07/2019 (Shift-3)**

(a) 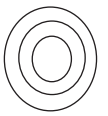
(b) 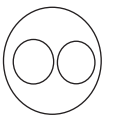
(c) 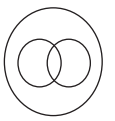
(d) 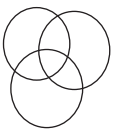

17. Mens, Players, Fathers **SSC CHSL 03/07/2019 (Shift-2)**

(a) 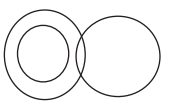
(b) 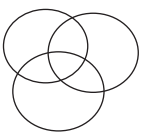
(c) 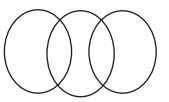
(d) 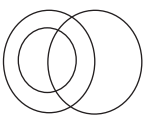

18. Lecturers, Singers, Men **SSC CHSL 03/07/2019 (Shift-1)**

(a) 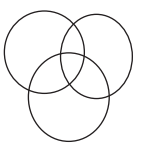
(b) 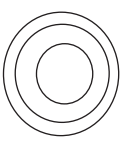
(c) 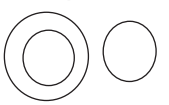
(d) 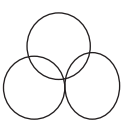

19. Nurses, Doctors, Pharmacists **SSC CHSL 02/07/2019 (Shift-3)**

(a) 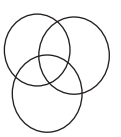
(b) 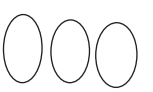
(c) 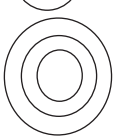
(d) 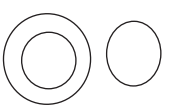

20. Mothers, Women, Pilots **SSC CHSL 02/07/2019 (Shift-2)**

(a) 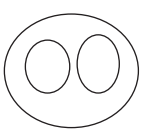
(b) 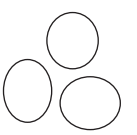
(c) 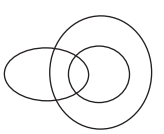
(d) 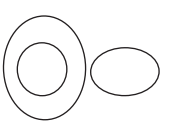

21. Raw Material, Labourers, Machines **SSC CHSL 02/07/2019 (Shift-1)**

(a) 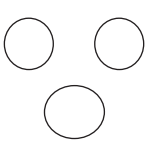
(b) 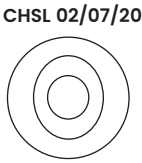
(c) 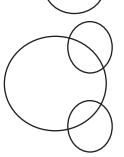
(d) 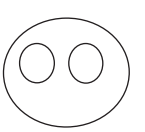

22. Laziness, Tension, Power **SSC CHSL 01/07/2019 (Shift-3)**

(a)
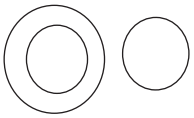

(b)
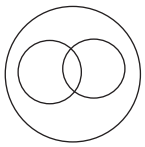

(c)
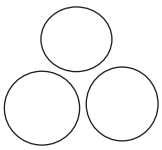

(d)
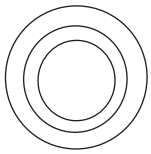

SOLUTION

1. (b) According to the question,

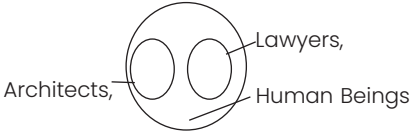

Lawyers, Architects, Human Beings

Hence, option (b) is correct.

2. (c) According to the question,

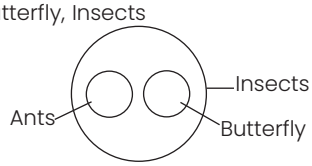

Ants, Butterfly, Insects

Ants and Butterfly are in the category of insects.
Hence, option (c) is correct.

3. (d) According to the question,

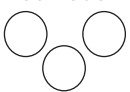

Wools, Wood, Leather
No relation between each other

Hence, option (d) is correct.

4. (a) According to the question,

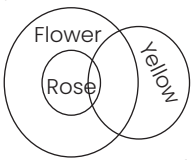

Flower, Rose, Yellow

Roses are flowers and some flowers and roses can be yellow.
Hence, option (a) is correct.

5. (a) According to the question,

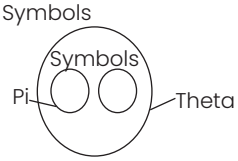

Pi, Theta, Symbols

Pi and Theta are mathematical symbols.
Hence, option (a) is correct.

6. (a) According to the question,

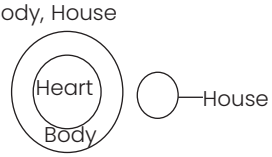

Heart, Body, House

Hence, option (a) is correct.

7. (a) According to the question,

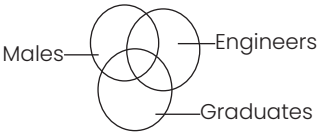

Graduates, Engineers, Males

Some males are engineers as well as graduates.

8. (d) According to the question,

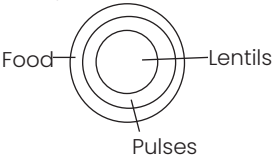

Lentils, Pulses, Food

Lentils $\xrightarrow{\text{Type of}}$ Pulses $\xrightarrow{\text{Type of}}$ Food

Hence, option (d) is correct.

9.

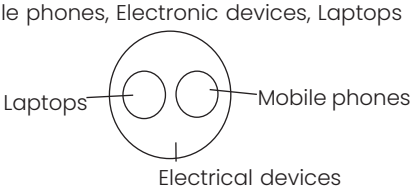

(d) According to the question,
Mobile phones, Electronic devices, Laptops

Laptops and Mobile phones are electronic devices.
Hence, option (d) is correct.

10.

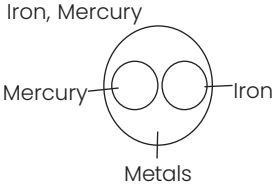

(c) According to the question,
Metal, Iron, Mercury

Mercury and Iron are metals.
Hence, option (c) is correct.

11.

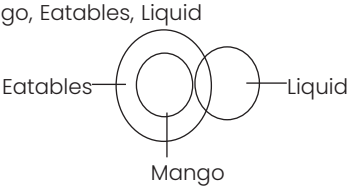

(c) According to the question,
Mango, Eatables, Liquid

All mangoes are eatable and some liquids are eatable.
Hence, option (c) is correct.

12.

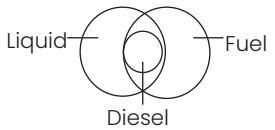

(b) According to the question,
Fuel, Diesel, Liquid

Hence, option (b) is correct.

13.

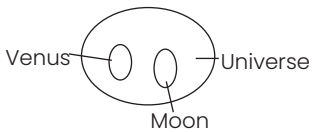

(a) According to the question,
Moon, Venus, Universe

Venus and Moon are situated in Universe.
Hence, option (a) is correct.

14.

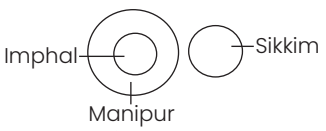

(d) According to the question,
Sikkim, Manipur, Imphal.

Sikkim and Manipur are states and Imphal is the capital of Manipur.
Hence, option (d) is correct.

15.

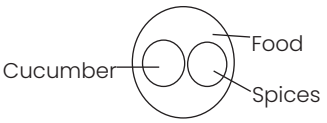

(c) According to the question,
Cucumber, Spices, Food

Cucumber and Spices are a part of food.
Hence, option (c) is correct.

16.

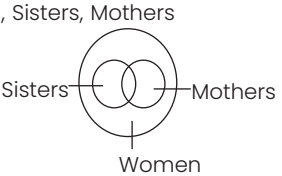

(c) According to the question,
Women, Sisters, Mothers

Hence, option (c) is correct.

17.

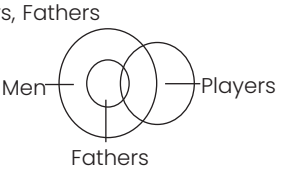

(d) According to the question,
Men, Players, Fathers

All fathers are men.
Some fathers and men can be players.
Hence, option (d) is correct.

18.

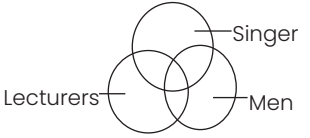

(a) According to the question,
Lecturers, Singers, Men

Hence, option (a) is correct.

19.

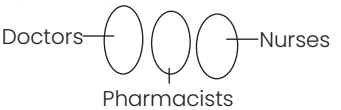

(b) According to the question,
Nurses, Doctors, Pharmacists

No relation between Pharmacists, Doctors and Nurses.
Hence, option (b) is correct.

20.

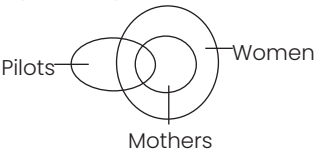

(c) According to the question,
Mothers, Women, Pilots

Hence, option (c) is correct.

21.

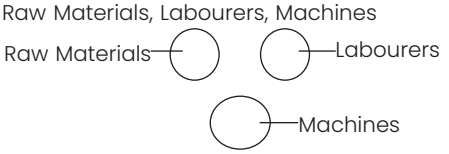

(a) According to the question,
Raw Materials, Labourers, Machines

No relation between each other.
Hence, option (a) is correct.

22.

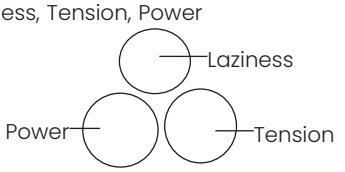

(c) According to the question,
Laziness, Tension, Power

Power, Tension, Laziness are different human feelings
Hence, option (c) is correct.

EXERCISE 8C

For SSC CGL and CPO Exam

Direction (1 to 11): Choose the Venn diagram which best illustrates the relationship among the three given classes:

1. Fruit, Vegetable, Apple **SSC CGL 13/06/2019 (Shift-3)**

(a)

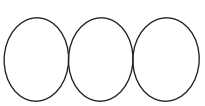

(b)

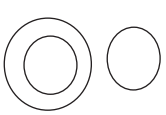

(c)

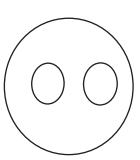

(d)

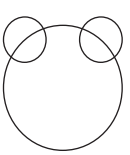

2. Indians, Females, Voters **SSC CGL 10/06/2019 (Shift-1)**

(a) 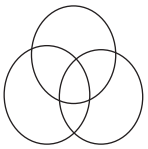
(b) 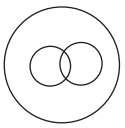
(c) 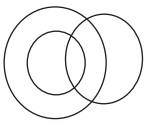
(d) 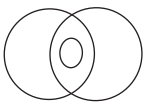

3. Villagers, Poor Persons, Males **SSC CGL 07/06/2019(Shift-3)**

(a) 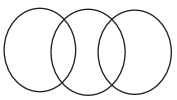
(b) 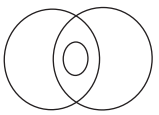
(c) 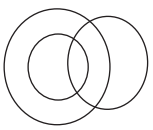
(d) 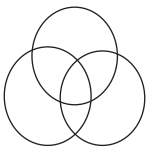

4. Graduates, Teachers, Literates **SSC CGL 07/06/2019(Shift-2)**

(a) 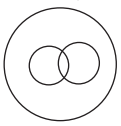
(b) 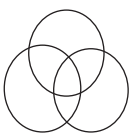
(c) 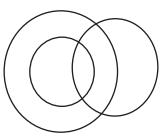
(d) 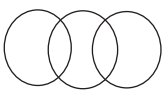

5. Crocodiles, Aquatic animals, Reptiles **SSC CGL 07/06/2019 (Shift-1)**

(a) 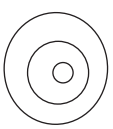
(b) 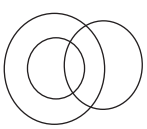
(c) 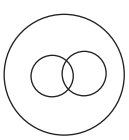
(d) 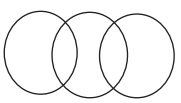

6. Women, Entrepreneurs, Engineers **SSC CGL 06/06/2019(Shift-3)**

(a) 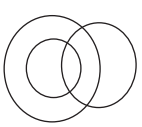
(b) 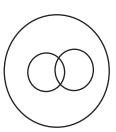
(c) 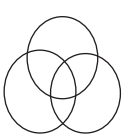
(d) 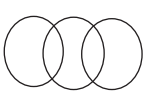

7. Doctors, Salaried Persons, Parents **SSC CGL 06/06/2019 (Shift-2)**

(a) 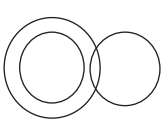
(b) 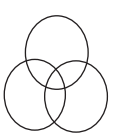
(c) 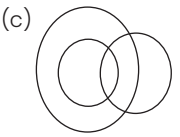
(d) 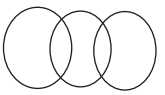

8. Snakes, Reptiles, Poisonous **SSC CGL 06/06/2019 (Shift-1)**

(a) 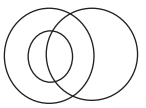
(b) 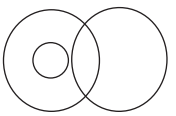
(c) 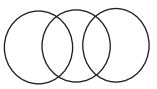
(d) 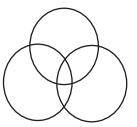

9. Graduates, Literates and Hardworking **SSC CGL 04/06/2019 (Shift-3)**

(a) 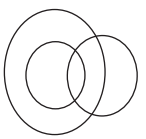
(b) 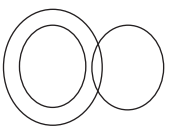
(c) 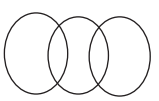
(d) 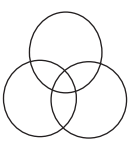

10. Parents, Rich Persons, Farmers **SSC CGL 04/06/2019 (Shift-2)**

(a) 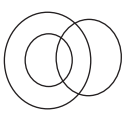
(b) 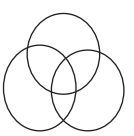
(c) 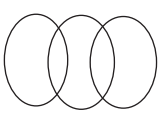
(d) 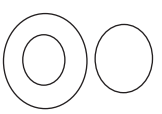

11. Uncle, Relatives, Rich **SSC CGL 04/06/2019 (Shift-1)**

(a) 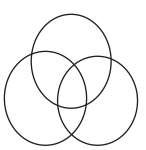
(b) 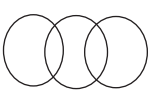
(c) 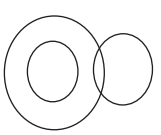
(d) 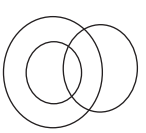

12. Which one of the following figures represents bowl, table and crockery? **SSC CGL 11/06/2019 (Shift-2)**

(a) 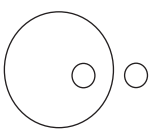
(b) 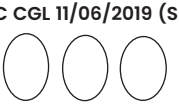
(c) 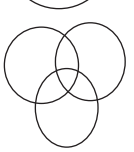
(d) 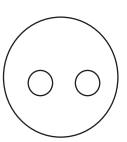

13. Which one of the following figures represents wheat, mustard and cabbage? **SSC CGL 11/06/2019 (Shift-1)**

(a) 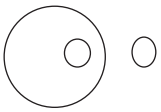

(b) 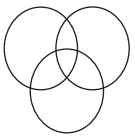

(c) 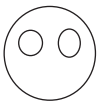

(d) 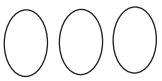

14. Which one of the following figures represents players, singers and students? **SSC CGL 10/06/2019 (Shift-3)**

(1) 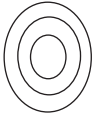

(2) 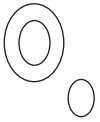

(3) 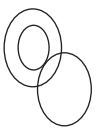

(4) 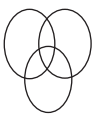

(a) 1 (b) 2 (c) 3 (d) 4

15. Which one of the following figures represents students, teachers and schools? **SSC CGL 10/06/2019 (Shift-2)**

(a) 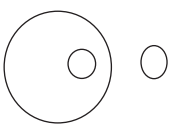

(b) 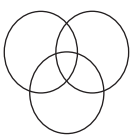

(c) 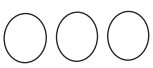

(d) 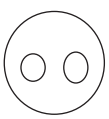

16.

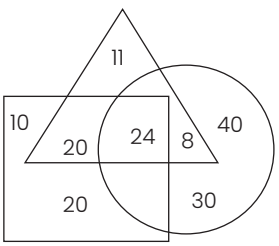

In the Venn diagram shown here, the triangle represents 'students', the circle represents 'diploma holders' and the quadrilateral represents 'graduates'. The numbers given in the diagram represent the number of persons of that particular category.

How many students are diploma holders but NOT graduates? **SSC CGL 13/06/2019 (Shift-2)**

(a) 8 (b) 11 (c) 40 (d) 30

17.

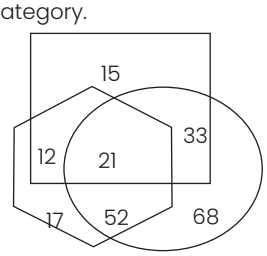

In the given Venn diagram, the hexagon represents 'farmers', the circle represents 'beneficiaries' and the square represents 'land-owners'. The numbers given in the diagram represent the number of persons in that particular category.

How many farmers are both land-owners and beneficiaries? **SSC CGL 13/06/2019 (Shift-1)**

(a) 21 (b) 55 (c) 12 (d) 52

18.

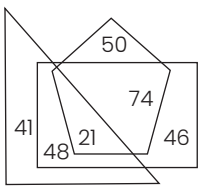

In the given venn diagram, the rectangle represents 'Women', the pentagon represents 'Entrepreneurs' and the triangle represents 'Mothers'. The number given in the diagram represents the number of persons in that particular category.

How many women are entrepreneurs but NOT mothers? **SSC CGL 12/06/2019 (Shift-3)**

(a) 21 (b) 74 (c) 50 (d) 46

19.

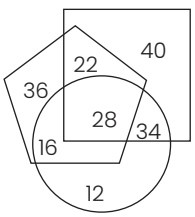

In the given Venn diagram, the pentagon represents 'cricketers', the square represents 'Chess players' and the circle represents 'Clerks'. The numbers given in the diagram represent the number of persons in that particular category. **SSC CGL 12/06/2019 (Shift-2)**

How many cricketers are chess players but NOT clerks?

(a) 22 (b) 34 (c) 40 (d) 36

20.

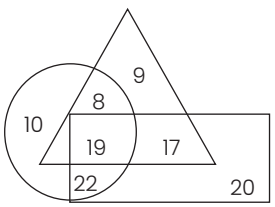

In the given venn diagram, the circle represents 'businessmen', the triangle represents 'landlords' and the rectangle represents 'income tax payers'. The numbers given in the diagram represent the number of persons in that particular category.

How many businessmen are taxpayers but NOT landlords? **SSC CGL 12-06-2019 (Shift-1)**

(a) 8 (b) 22 (c) 17 (d) 19

21.

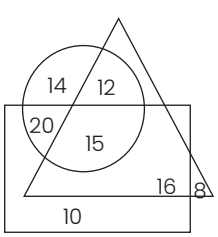

In the venn diagram given below, the 'Circle represents 'Ladies', the 'triangle' represents 'Constables' and the 'square' represents 'Married Persons'. The numbers given in the diagram represent the number of persons of that particular category. How many lady constables are not married?

SSC CGL 11-06-2019 (Shift-3)

(a) 15 (b) 8 (c) 12 (d) 14

SOLUTIONS

1.

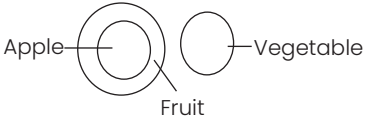

(b) According to the question,
Fruit, Vegetable, Apple

Hence, option (b) is correct.

2.

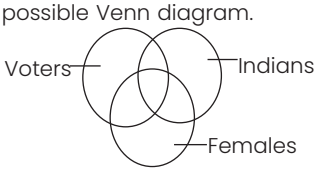

(a) According to the question,
Indians, Females, Voters
Least possible Venn diagram.

Hence, option (a) is correct.

3.

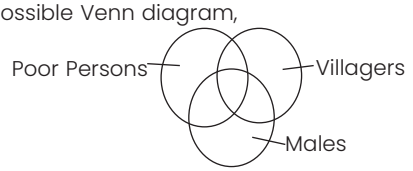

(d) According to the question,
Villagers, Poor Persons, Males
Possible Venn diagram,

Hence, option (d) is correct.

4.

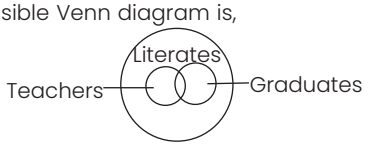

(a) According to the question,
Graduates, Teachers, Literates
Possible Venn diagram is,

Hence, option (a) is correct.

5.

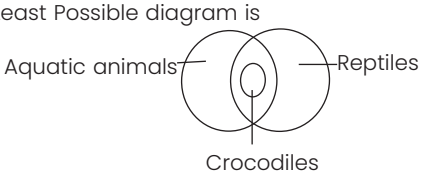

(c) According to the question,
Crocodiles, Aquatic animals, Reptiles
Least Possible diagram is

Hence, option (c) is correct.

6.

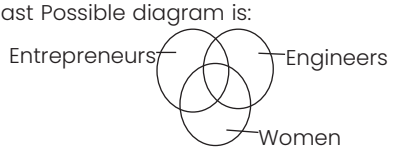

(c) According to the question,
Women, Entrepreneurs, Engineers
Least Possible diagram is:

Hence, option (c) is correct.

7.

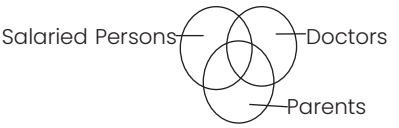

Doctors, Salaried Persons, Parents

Least Possible diagram is:

(b) According to the question,

Relation between each other
Hence, option (b) is correct.

8.

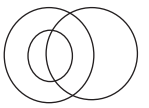

(a) According to the question,
Snakes, Reptiles, Poisonous
Least possible Venn diagram is:

Some snakes are poisonous and all snakes are reptiles.
Hence, option (a) is correct.

9.

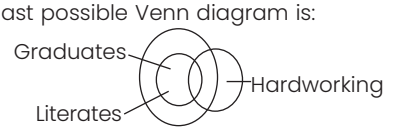

(a) According to the question,
Graduates, Literals and Hardworking
Least possible Venn diagram is:

Hence, option (a) is correct.

10.

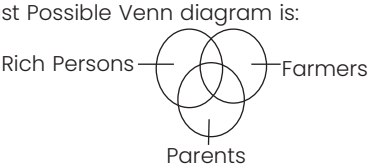

(b) According to the question,
Parents, Rich Persons, Farmers
Least Possible Venn diagram is:

Hence, option (b) is correct.

11.

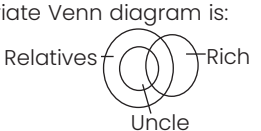

(d) According to the question,
Uncle, Relatives, Rich
Appropriate Venn diagram is:

Hence, option (d) is correct.

12.

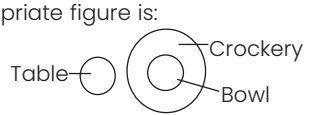

(a) According to the question,
Represents Bowl, Table and Crockery
Appropriate figure is:

Hence, option (a) is correct.

13.

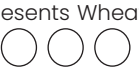

(d) According to the question,
Represents Wheat, Mustard and Cabbage

Cabbage → Vegetable
Mustard → Crop
Wheat → Grain
Hence, option (d) is correct.

14.

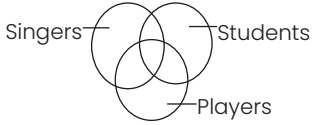

(d) According to the question,
Represents Players, Singers, and Students

Hence, option (d) is correct.

15.

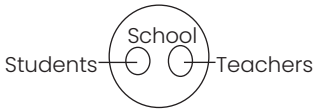

(d) According to the question,
Represents Students, Teachers, Schools

Hence, option (d) is correct.

16.

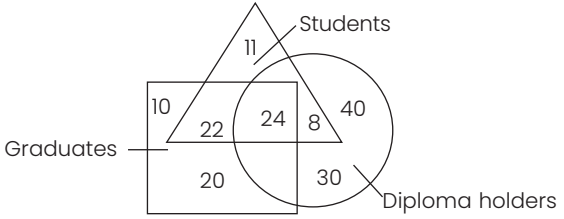

(a) According to the question,

No. of diploma holder students = 8
Hence, option (a) is correct.

17.

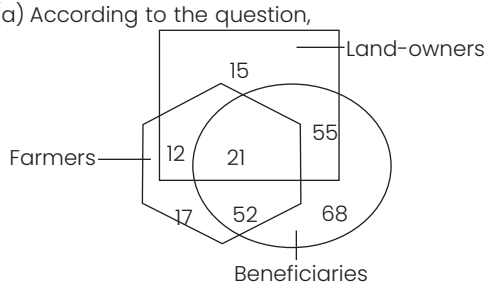

(a) According to the question,

No. of farmers (both land owners + beneficiaries) = 21
Hence, option (a) is correct.

18.

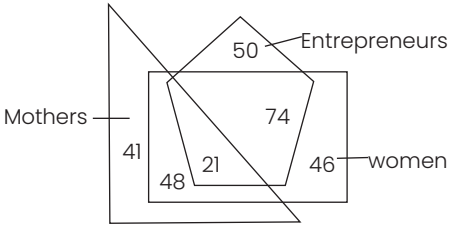

(b) According to the question,

No. of women (Entrepreneurs not mothers) = 74
Hence, option (b) is correct.

19.

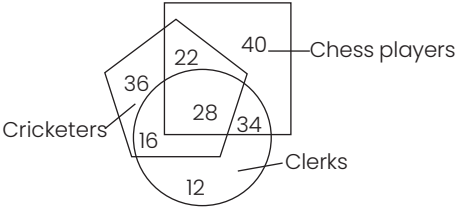

(a) According to the question,

No. of Cricketers (chess players not clerks) = 22
Hence, option (a) is correct.

20.

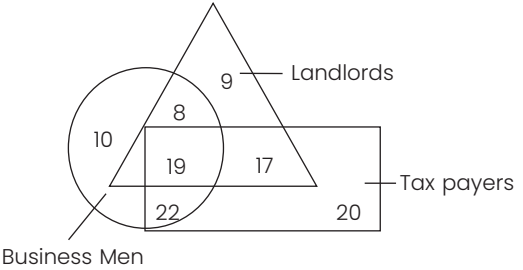

(b) According to the question,

No. of businessmen are tax payers but not landlords = 22
Hence, option (b) is correct.

21.

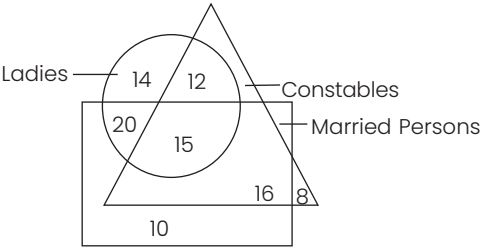

(c) According to the question,

No. of Lady constables but not married = 12
Hence, option (c) is correct.